Number Bonds of 20

Can you find the missing number bond to make 20?

5

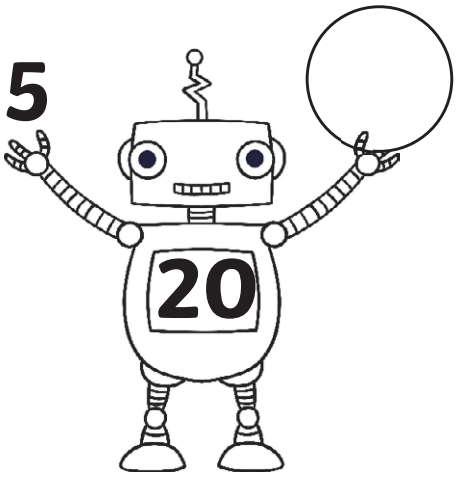

13

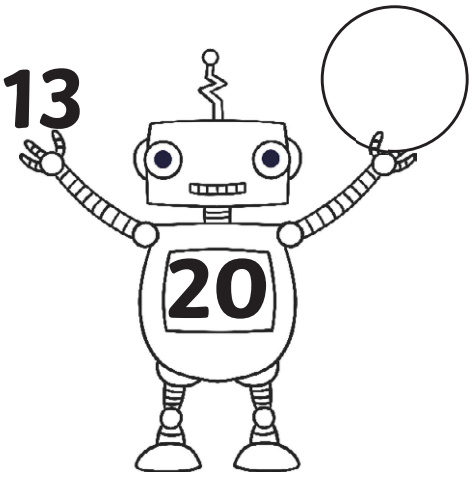

10

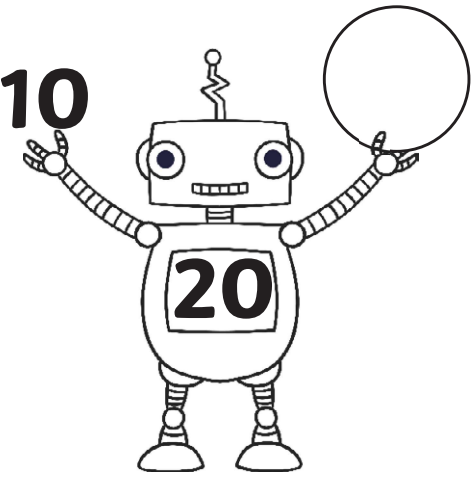

14

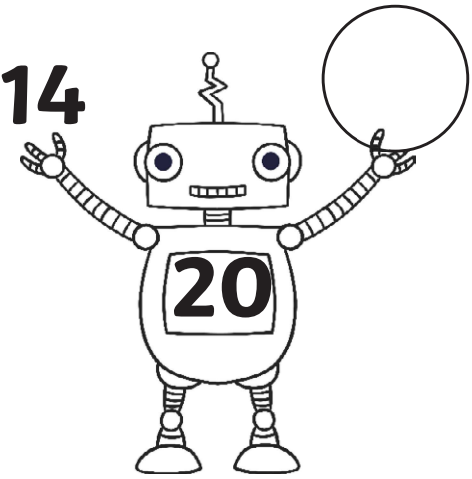

3

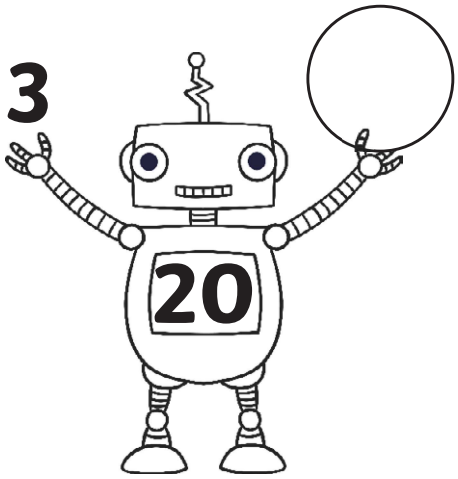

19

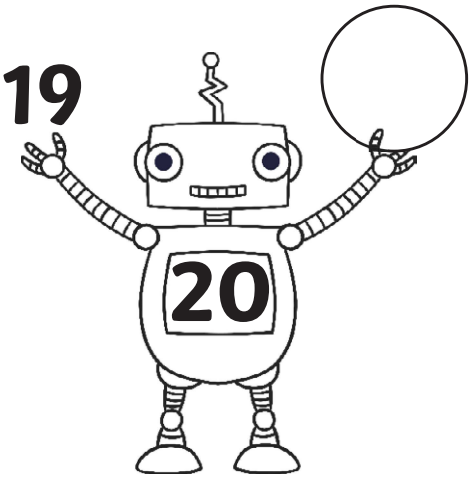

6

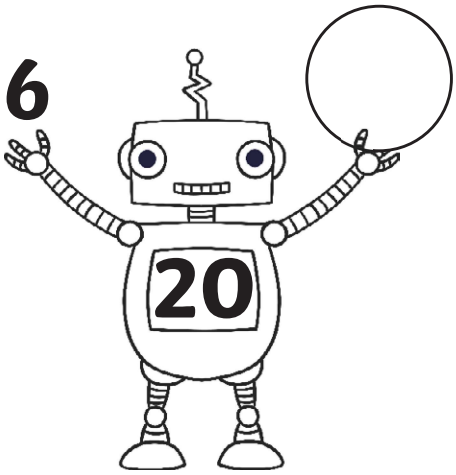

16

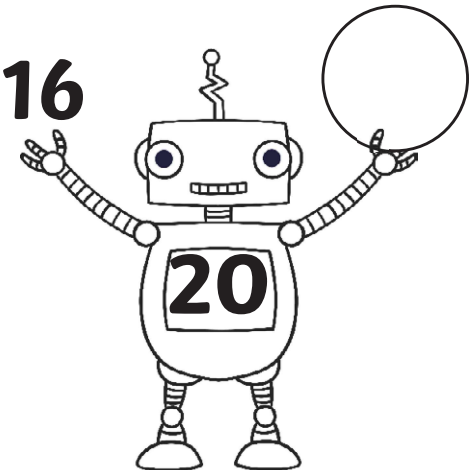

8

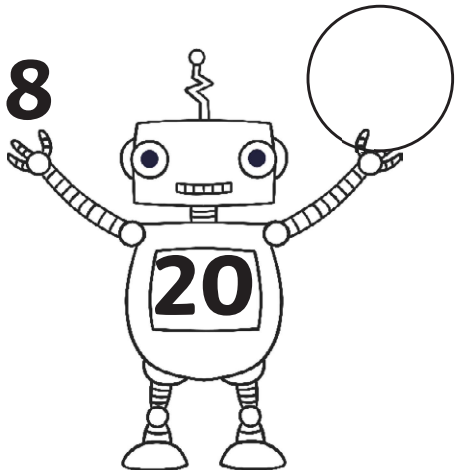

twinkl Quality Standard Approved
Proudly Teacher Created

Subtract the stress, multiply the fun — try our Maths App!
twinkl.co.uk/apps/maths
MATHS APP

Number Bonds **Answers**

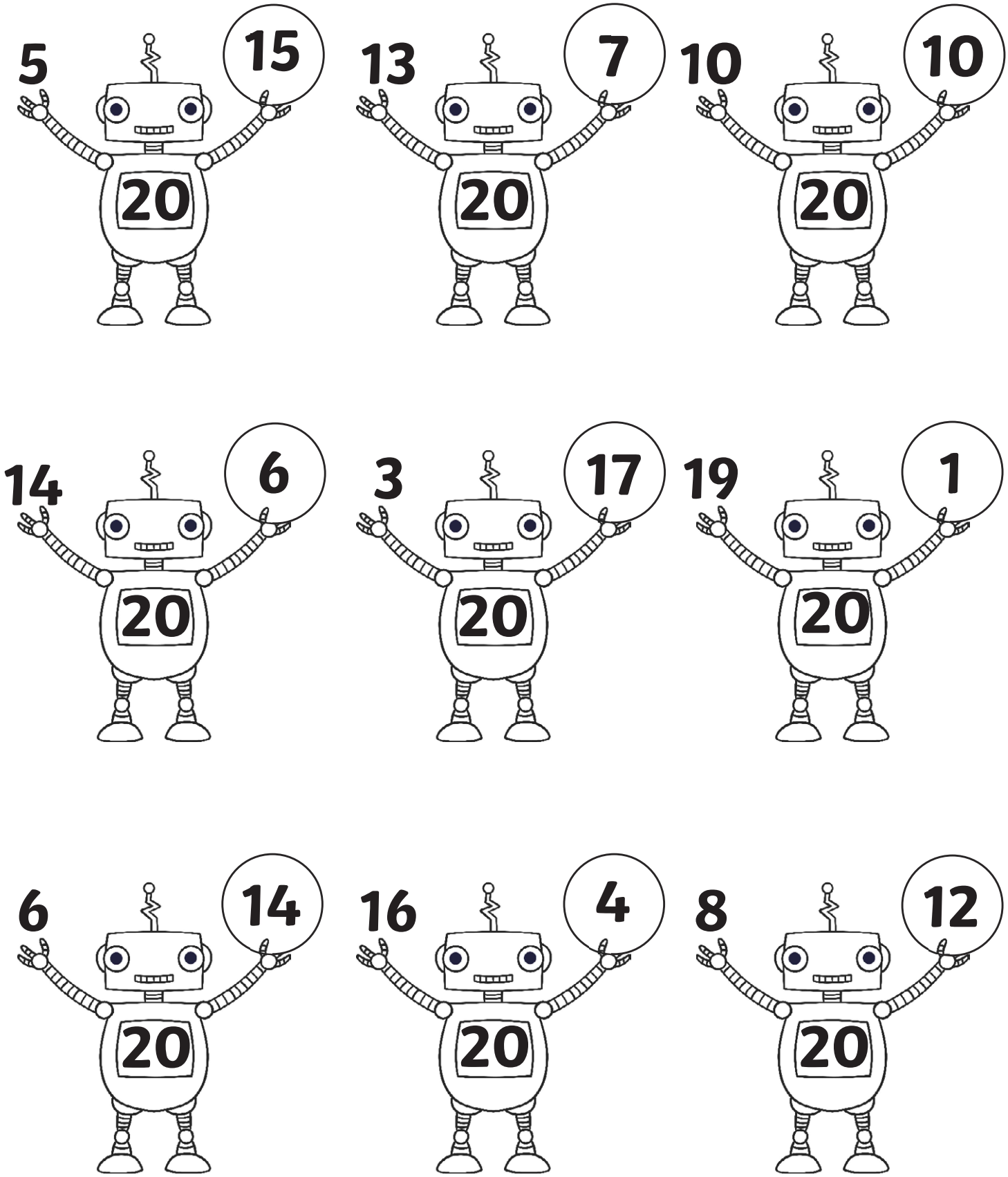

Subtract the stress, multiply the fun — try our Maths App!
twinkl.co.uk/apps/maths